EMG Education

Grade 1 Revision

Name: .....

Class: .....

EMG Education

A. ENGLISH

1.

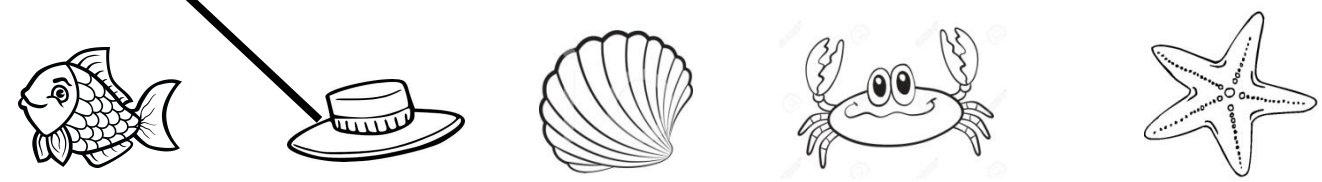

Draw and write

hat fish crab starfish shell

Draw	Trace	Write	Write
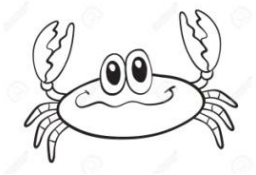	crab		
	hat		
	shell		
	starfish		
	fish		

EMG Education

2.

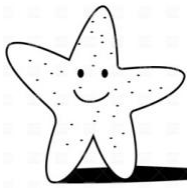

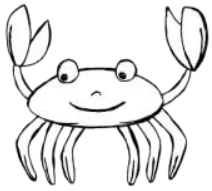

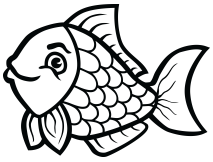

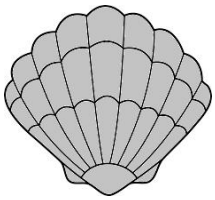

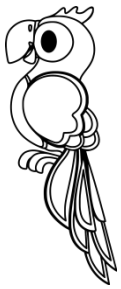

Draw a line from the word to the picture:

Trace

crab

shell

fish

parrot

starfish

EMG Education

3. Read and write

in 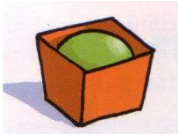	next to 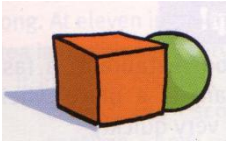
on 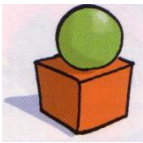	between 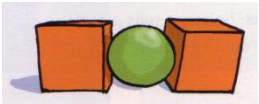
under 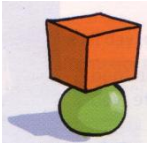	

in on under next to between

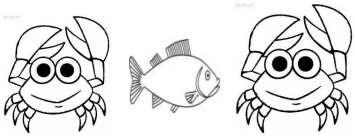	a) Where is the fish? It is _____ the crabs.
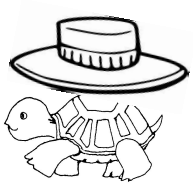	b) Where is the hat? It is _____ the turtle.
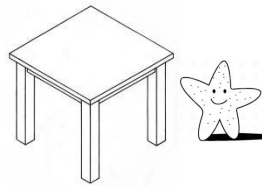	c) Where is the starfish? It is _____ the table.
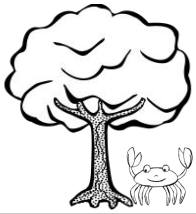	d) Where is the crab? It is _____ the tree.
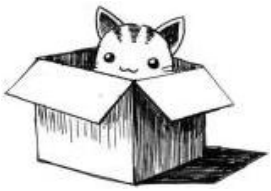	e) Where is the cat? It is _____ the box.

EMG Education

4. Read and write

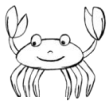
1 It is a _____.

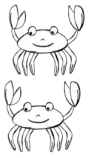
1 2 They are _____.

ship	turtles	balls	cat	rocks

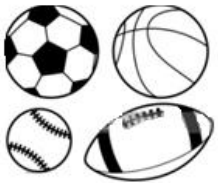

a) What are these?

They are balls.

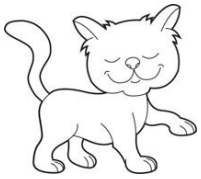

b) What is this?

It is a _____.

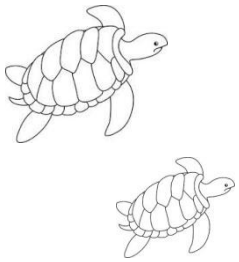

c) What are these?

They _____

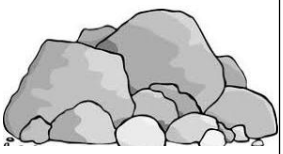

d) What are these?

_____

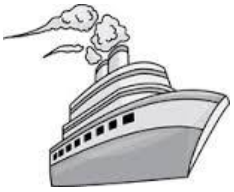

e) What is this?

_____

EMG Education

5. Read and write

What have they got?

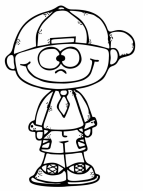

He has got a

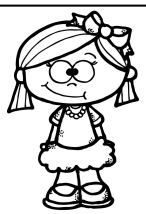

She has got a

fish	shell	~~crab~~	starfish	hat
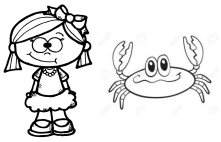	She has got a crab.			
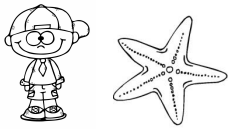	He has got a _____.			
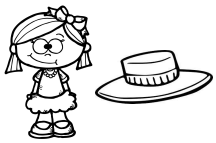	She _____			
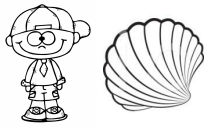	_____			
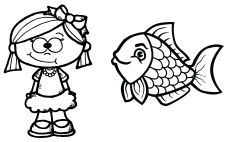	_____			

EMG Education

6.

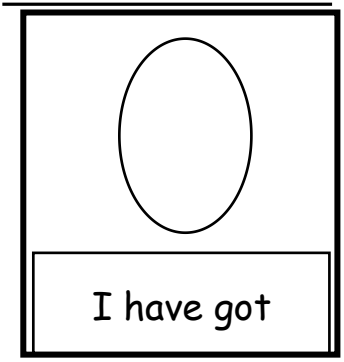

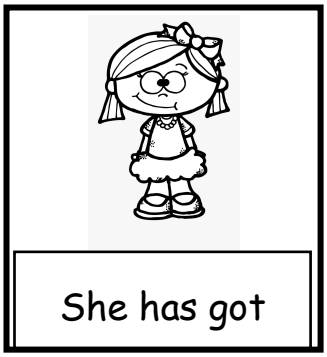

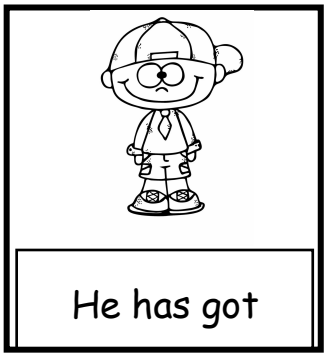

Read and write

a parrot	a shell	a hat	a starfish	a turtle

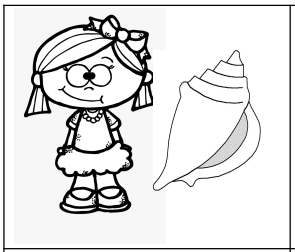	She has got a shell.
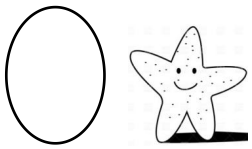	I have got a _____.
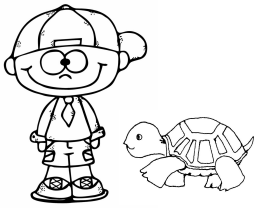	He _____
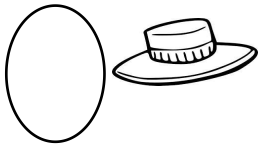	_____
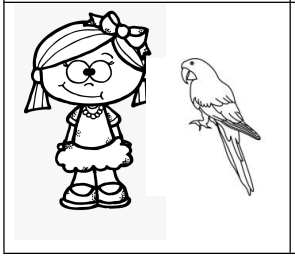	_____

EMG Education

7.What have they got?

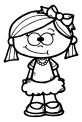 Has she got		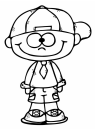 Has he got	
Yes, she has. 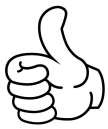	No, she hasn't. 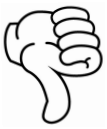	Yes, he has. 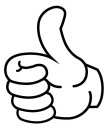	No, he hasn't. 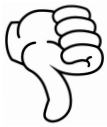

a) Has she got a shell? 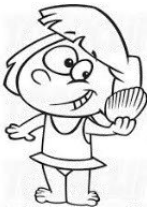 Yes, she has _____

b) Has he got a turtle? 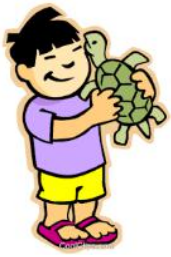 _____

c) Has she got a parrot? 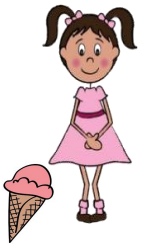 _____

d) Has he got an ice cream? 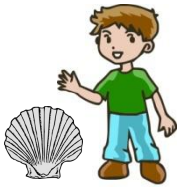 _____

e) Has she got a crab? 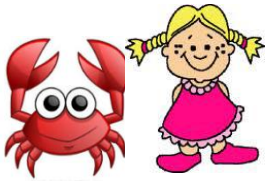 _____

EMG Education

Has she got		Has he got	
Yes, she has.	No, she hasn't.	Yes, he has.	No, he hasn't.

f) Has he got a turtle? 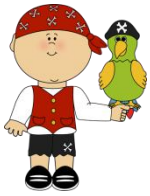 _____

g) Has she got a hat? 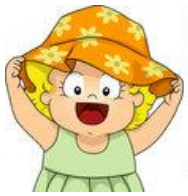 _____

h) Has she got a fish? 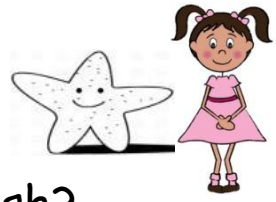 _____

i) Has he got an ice cream? 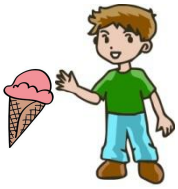 _____

j) Has she got a crab? 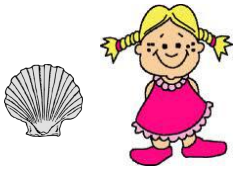 _____

EMG Education

B. MATHS

1. Adding and taking away:

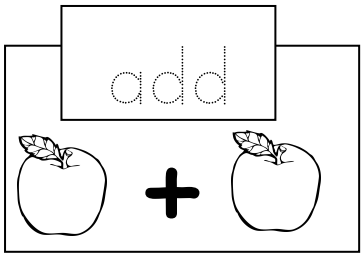

equals =

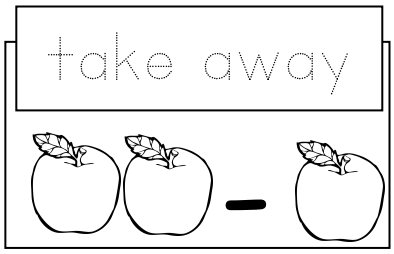

a	12 take away 3 equals	9	nine
b	5 add 5 equals	___	ten
c	9 take away 5 equals	___	four
d	16 add 3 equals	___	nineteen
e	13 add 2 equals	___	fifteen
f	17 take away 3 equals	___	fourteen
g	9 take away 9 equals	___	zero
h	18 add 2 equals	___	twenty
i	11 add 1 equals	___	twelve

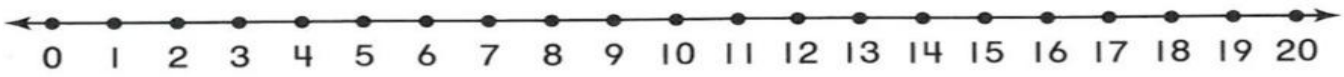

EMG Education

2. Trace the words and the numbers:

11 eleven	16 sixteen
12 twelve	17 seventeen
13 thirteen	18 eighteen
14 fourteen	19 nineteen
15 fifteen	20 twenty

3. Count and write the number name:

	twelve		_____
	_____		_____
	_____		_____
	_____		_____

EMG Education

4. Let's measure:

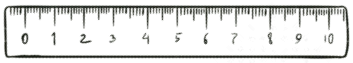

= ruler cm = centimeters

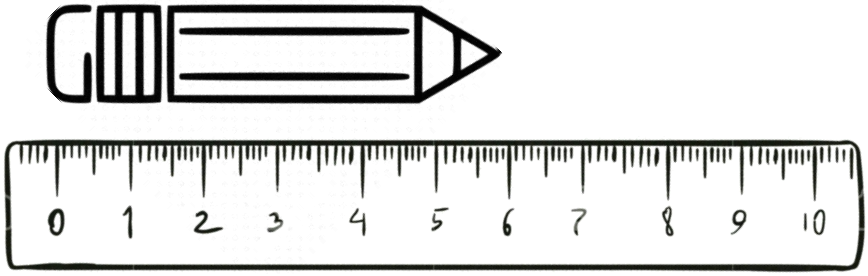

6 cm

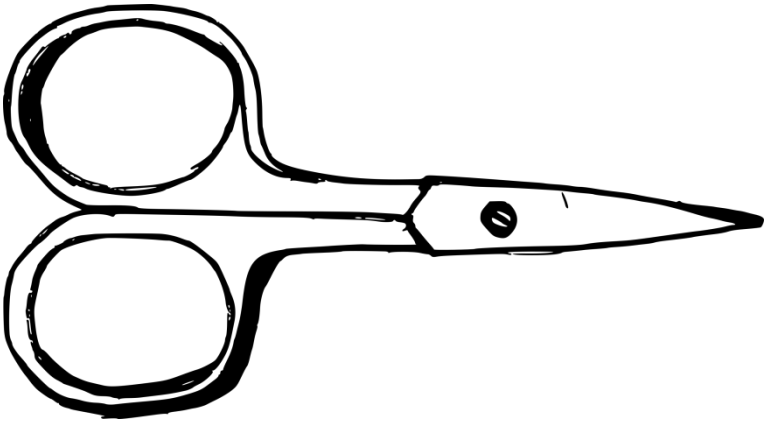

__ cm

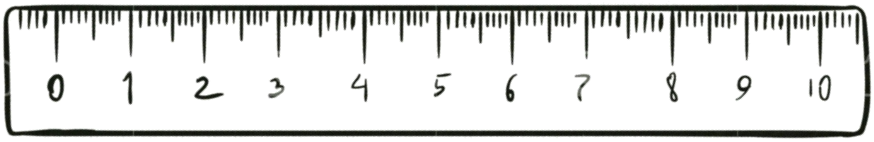

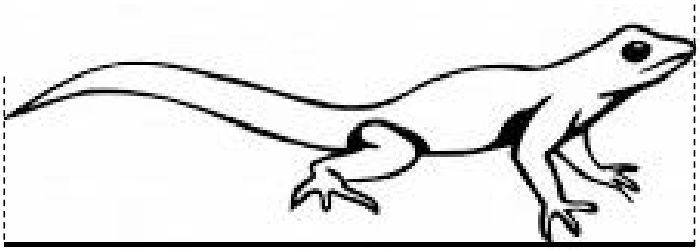

__ cm

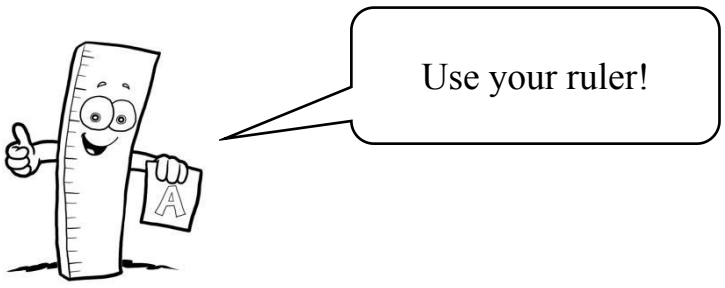

EMG Education

5. odd or even

even
2 4 6 8 10

odd
1 3 5 7 9

Draw circles and write odd or even:

7
odd

10
even

8
_____

13
_____

16
_____

6
_____

11
_____

EMG Education

C. Science

Write the words and then find them.

h	j	k	e	e	s	p
z	w	t	y	i	n	j
l	t	o	u	c	h	e
l	k	i	e	w	q	t
e	z	q	a	c	v	s
m	o	h	e	a	r	a
s	n	u	u	t	b	t

hear touch smell taste see

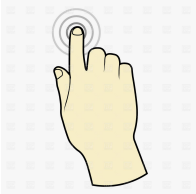

_____

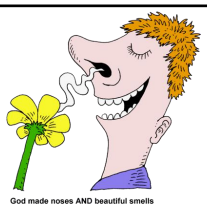

_____

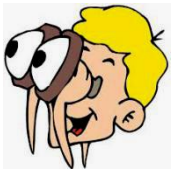

_____

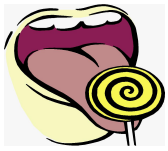

_____

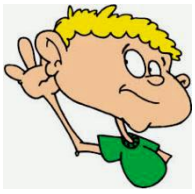

_____

Read and write:

I see with my eyes.

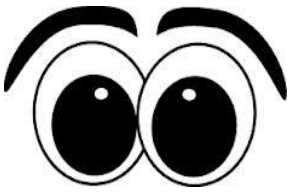

I smell with my nose.

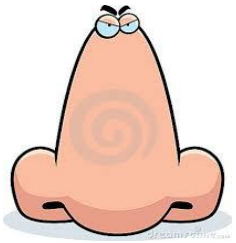

I touch with my hands.

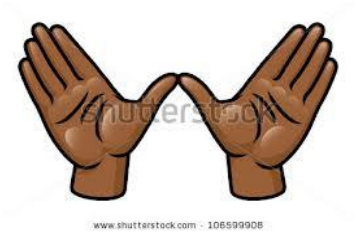

I hear with my ears.

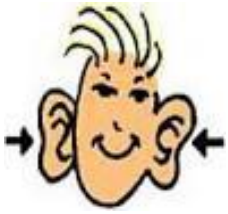

I taste with my tongue.

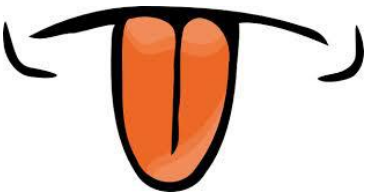